English Quiz #4

Name: _____

1)

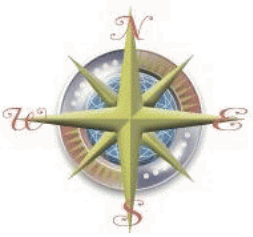

Fill in the names of the directions on this compass image.

2)

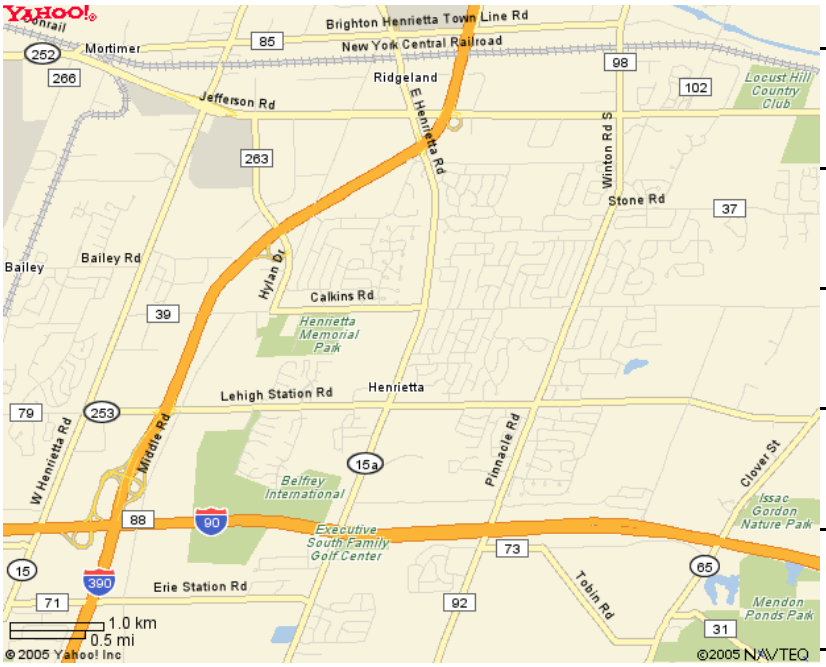

Use this map to give directions from the intersection of 252 and 15 to the intersection of 73 and 65.

_____

_____

_____

_____

_____

_____

_____

3) 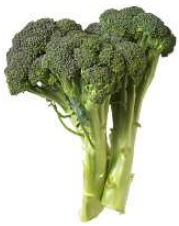 This is _____.

4) 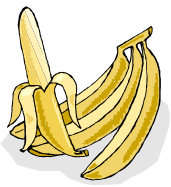 These are _____.